Sirdaryo viloyati pedagogika markazi

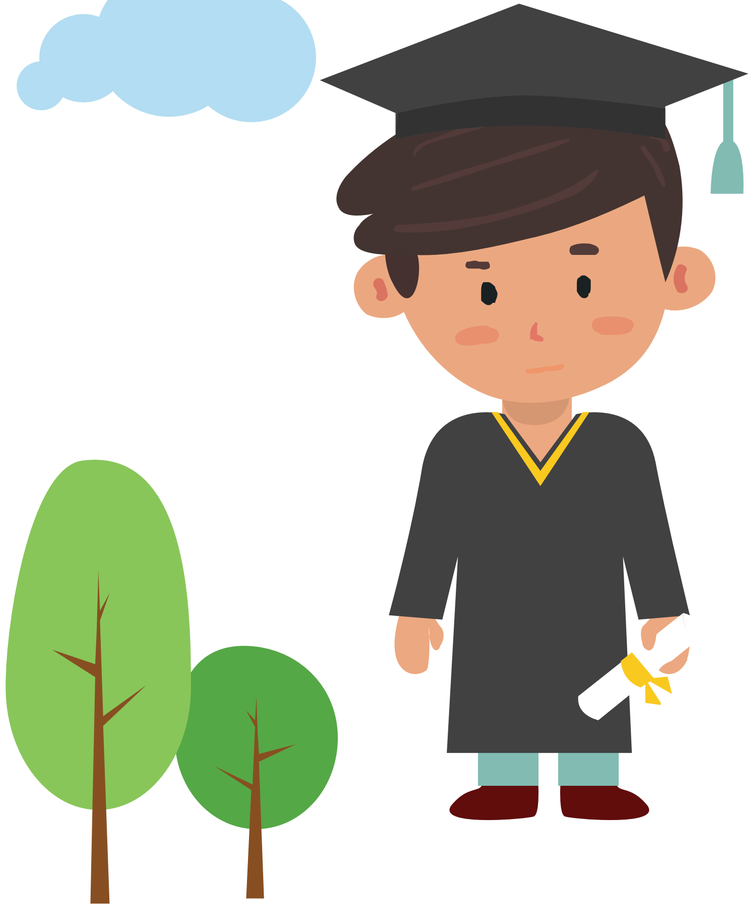

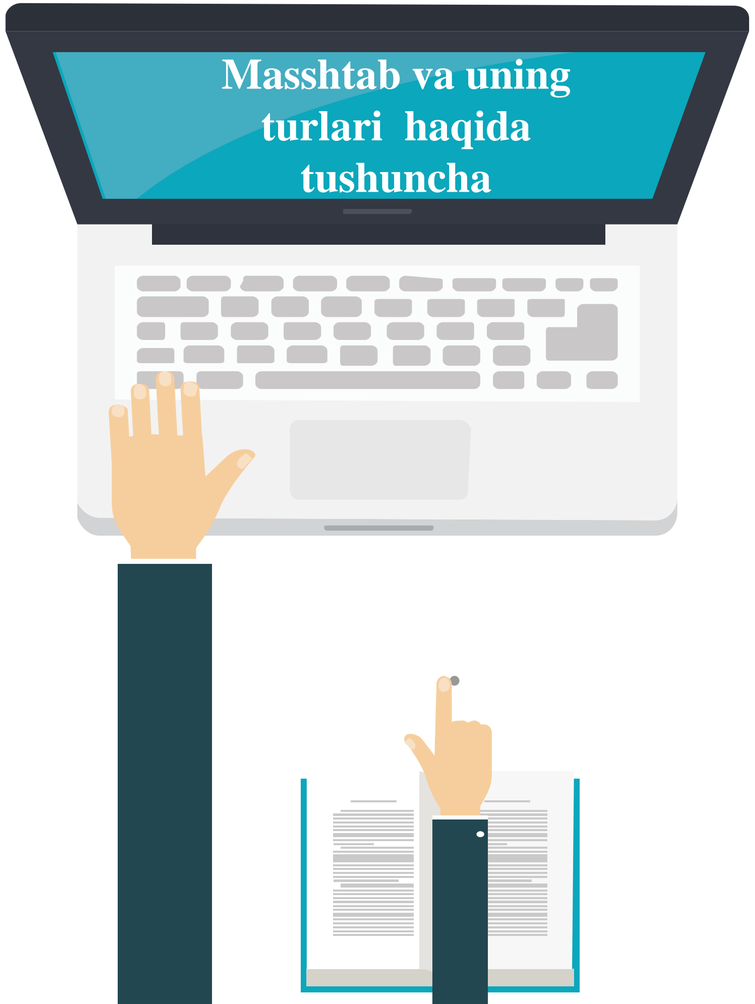

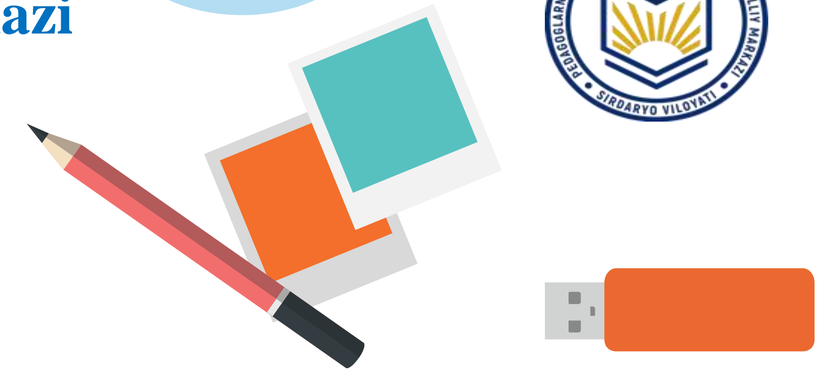

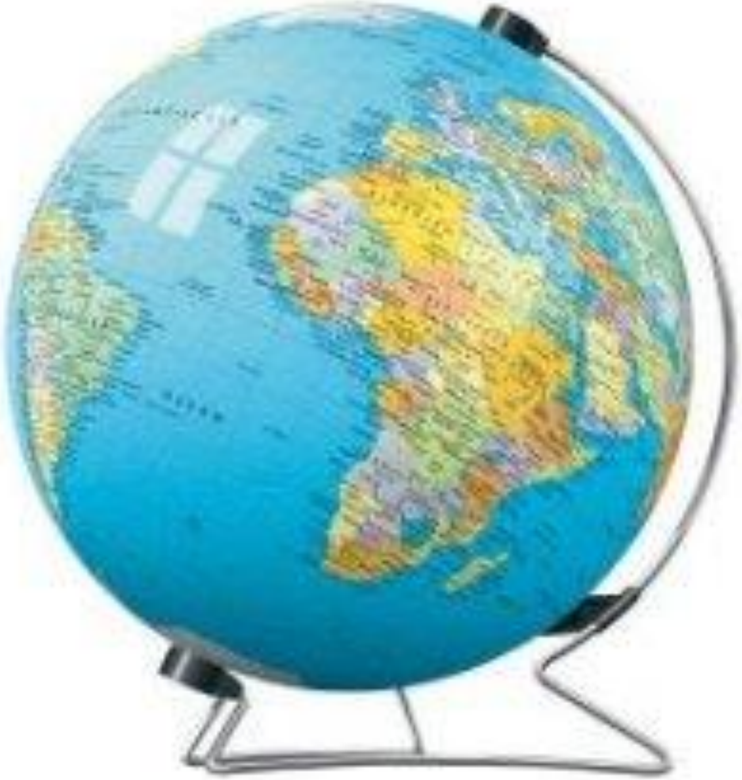

Yo‘ldoshev Abdurauf

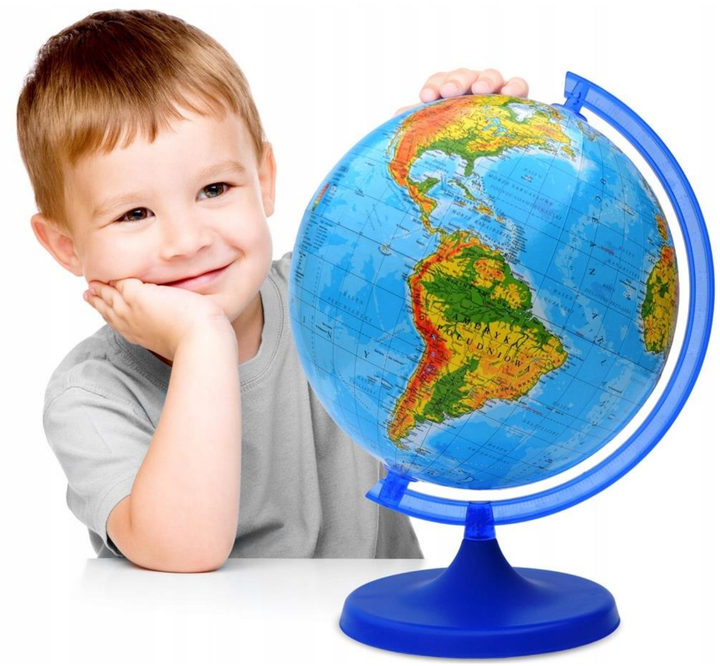

Masshtab

Umumta’lim maktablarida geografiya fani 7 – sinfdan boshlanib, darslikdagi amaliy mashg‘ulotlar bilan bog‘liq dastlabki mavzu bu – masshtab.

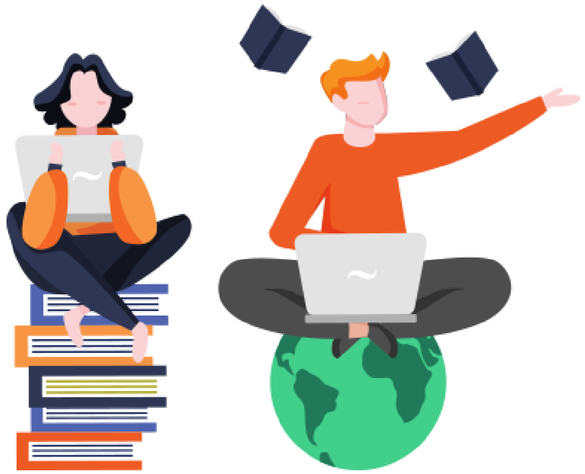

MASSHTAB

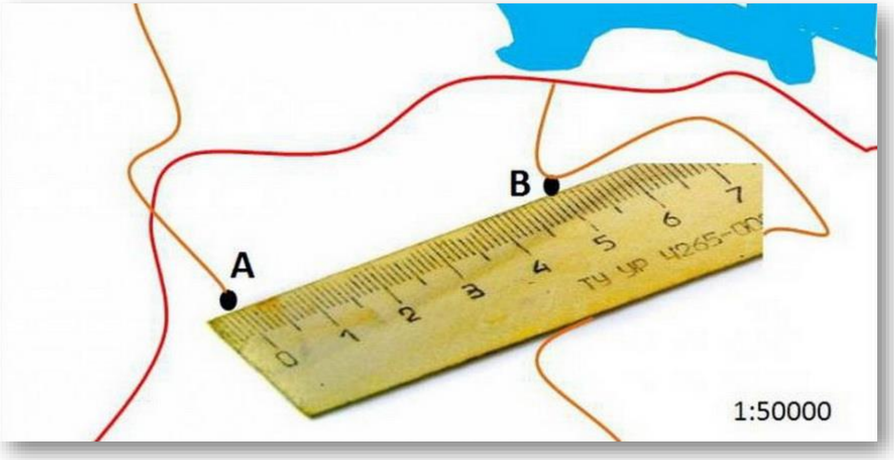

Yer sirtidagi ikkita nuqta orasidagi haqiqiy masofani planda (rejada), xaritada yoki globusda qancha marta kichraytirilib tasvirlanganligini ko‘rsatuvchi kasr songa - masshtab deyiladi.

MASSHTAB TURLARI

Masshtab uch xil bo‘ladi: sonli masshtab, nomli masshtab va chiziqli masshtab.

1 sm da 1km ……. nomli masshtab

1: 100 000 ……. sonli masshtab

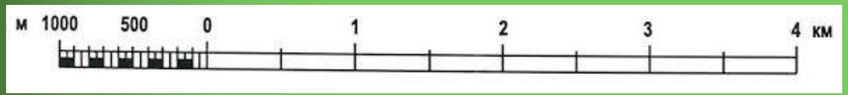

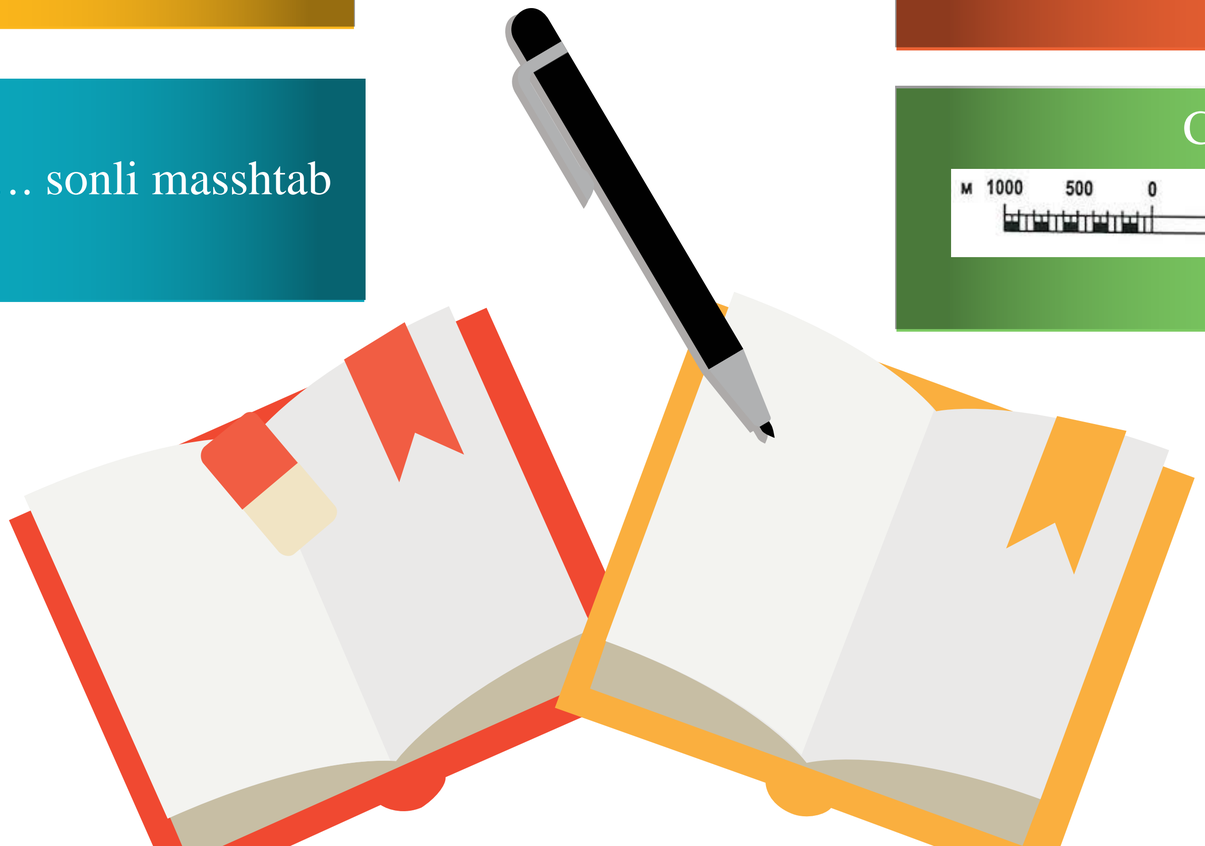

Chiziqli masshtab

MASSHTAB

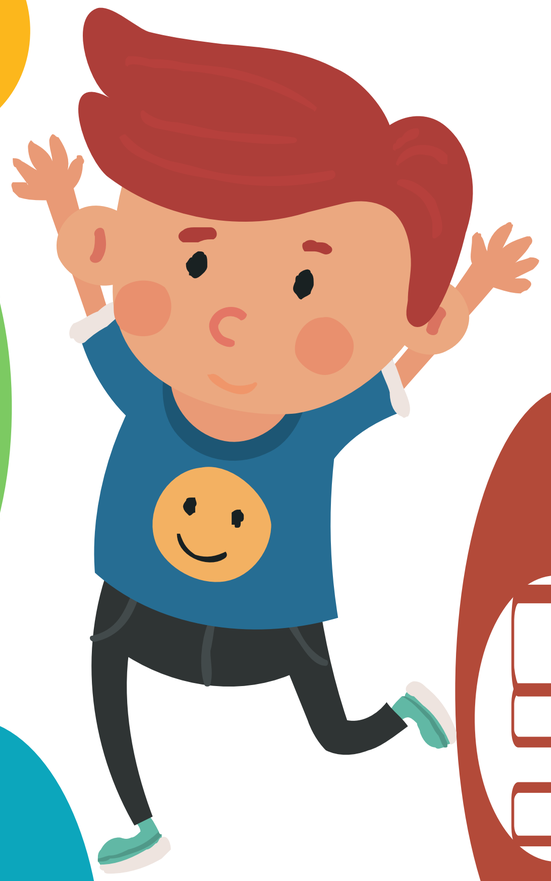

1 1000000

Masshtabdagi 1 raqami xarita, globus yoki plandagi istalgan 1 sm masofani bildiradi.

Masshtabda eng muhim narsa sonli masshtabni nomli masshtabga, nomli masshtabni sonli masshtabga aylantirishdir.

1: 1000000

Masshtabdagi 1000000 soni xarita, globus yoki plandagi istalgan 1 sm masofaning hayotda qancha masofaga tengligini bildiradi.

Sonli masshtabni nomli masshtabga aylantirish

Agar sonli masshtabda nollar soni 5 ta va undan ortiq bo‘lsa orqadagi 5 ta nol o‘chiriladi va nomli masshtab kilometrda beriladi.

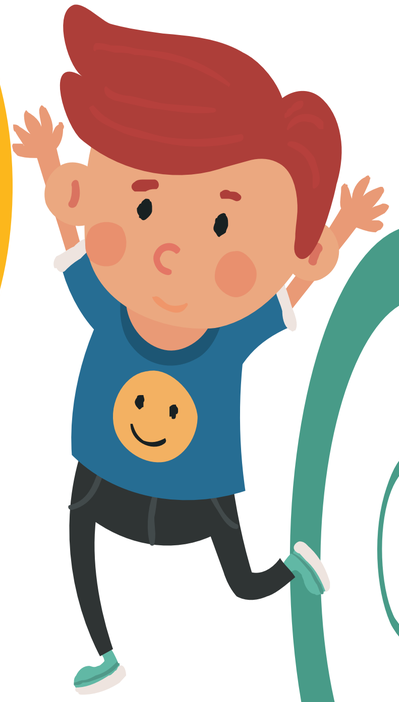

Nega 5 ta nol o‘chiriladi ?

Sabab !

1 m = 100 sm
10 m = 1000 sm
100 m = 10000 sm
1000 m =100000 sm
1000 m = 1 km

Masalan: 1:1000000 ko‘rinishdagi sonli masshtabni nomli masshtabga aylantiramiz.

1:10~~000000~~ = 1sm da 10 km bo‘ladi.

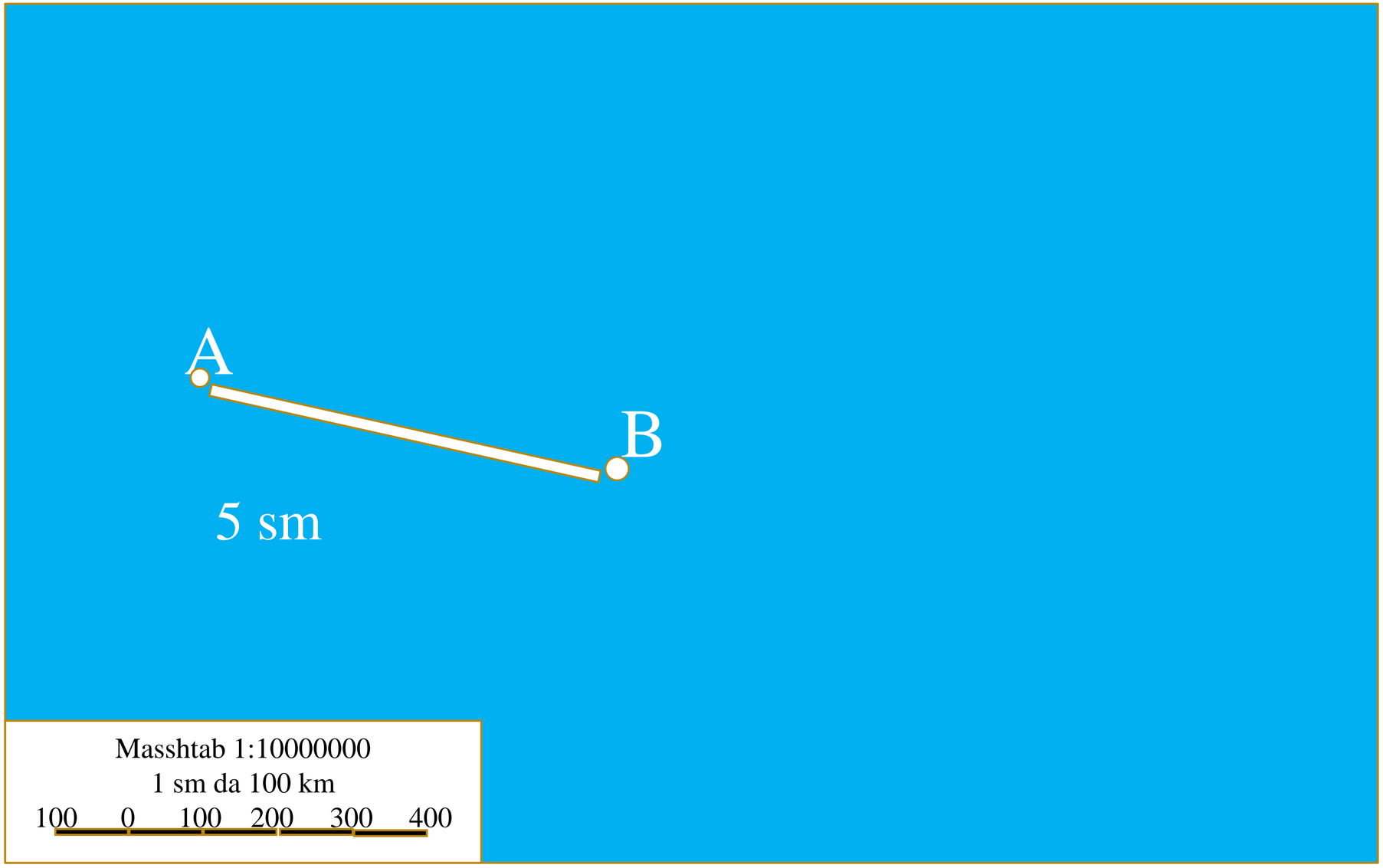
A
B
5 sm
Masshtab 1:10000000
1 sm da 100 km
100 0 100 200 300 400

MASSHTABGA DOIR MASALALARNING ISHLANISH USULLARI

1-

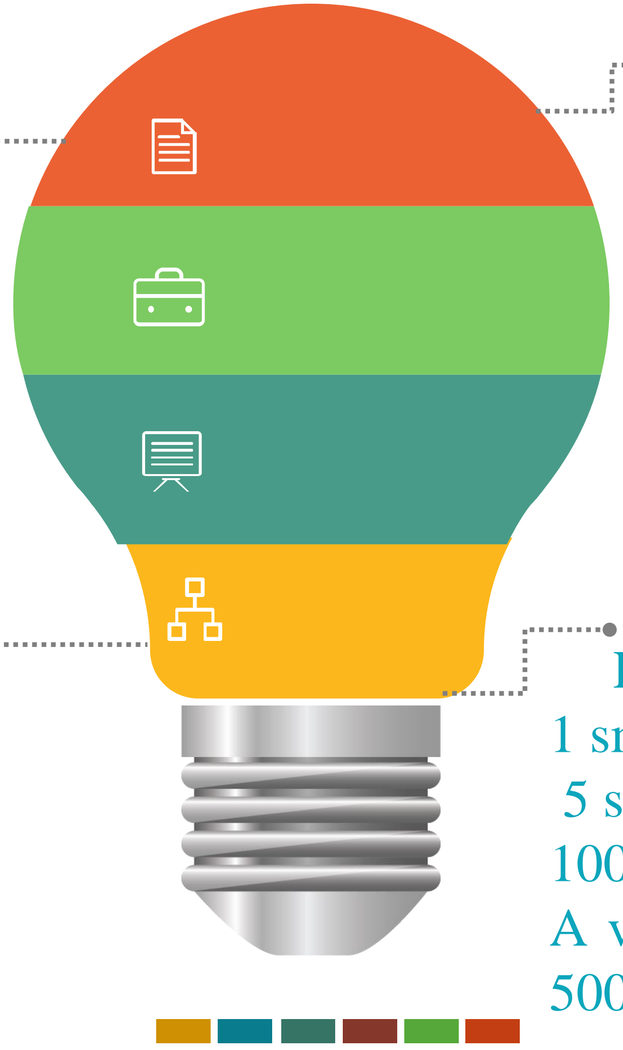

masala.
Bizga berilgan xaritada A va B nuqtalar orasidagi masofa 5 sm ga teng bo‘lsa, ushbu shaharlar orasidagi masofa hayotda qancha masofani tashkil qiladi ?
Xarita masshtabi 1:10000000

Demak bizga berilgan masshtab bo‘yicha xaritadagi istalgan 1 sm masofa hayotda 100 km masofaga teng ekan..

Ishlanishi:
Dastlab xarita masshtabini ixchamlashtirib olamiz, ya’ni sm ni km ga o‘tkazamiz. Buning uchun masshtabdagi 5 ta nolni o‘chiramiz.
1:100~~00000~~ yani 1 sm da 100 km ni tashkil qiladi.

Endi proporsiya tuzamiz :
1 sm = 100 km
5 sm = X
10000000 x 5 =500~~00000~~
A va B shaharlar orasidagi masofa hayotda 500 km ga teng ekan.

Bizni ijtimoiy tarmoqlarda quyidagi rasmiy sahifalar orqali kuzatib boring !!!

t.me/sirdaryomilliymarkaz

https://www.youtube.com/channel/UCjOmnRRrcdAPjnV_8zys2Tg

https://www.facebook.com/SirdaryoPedagogikaMarkazi/

Website : https://sirdaryomoi.uz/

E’tiboringiz uchun tashakkur

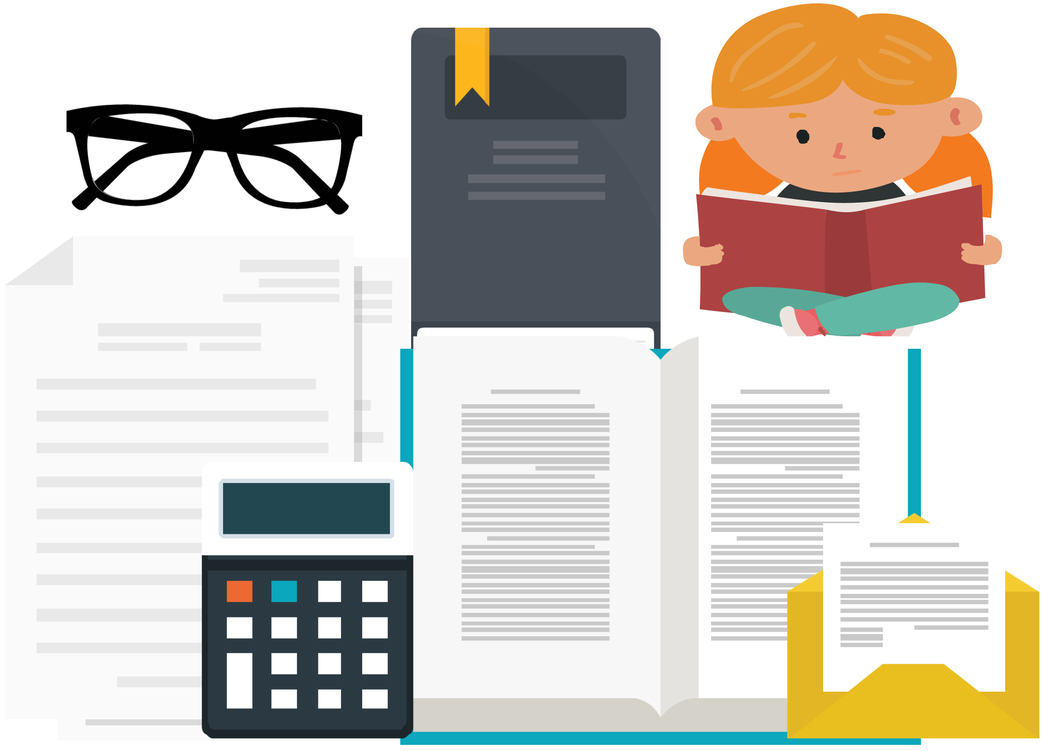

abduraufyoldoshev05@gmail.com